Bloemenveld

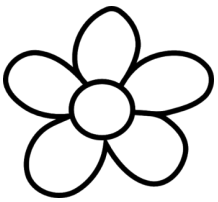

Doel
De positiewaarde van getallen oefenen.

Wat heb je nodig?
- Uitgeprinte bloemenvelden
- Uitgeprinte nakijkbladen
- Kleurpotloden: geel, rood, blauw en groen

Hoe werkt het?
- Print de bloemenvelden en nakijkbladen uit.
- Geef iedere leerling een bloemenveld. Er zijn verschillende niveaus beschikbaar (zie differentiatie).
- Zorg dat de leerlingen over alle kleuren potloden beschikken.
- Laat de leerlingen hun werk nakijken met een nakijkblad of kijk zelf het werk na.

Differentiatie
- Bloemenveld 1: tienen en enen.
- Bloemenveld 2: honderden, tienen en enen.
- Bloemenveld 3: duizenden, honderden, tienen en enen.

Onderwijswereld-PO.nl
juf sooph

Bloemenveld 1

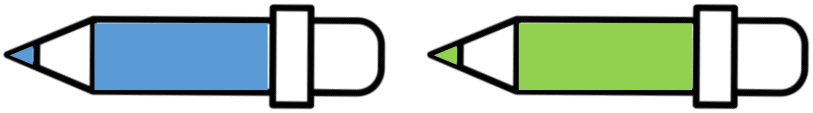

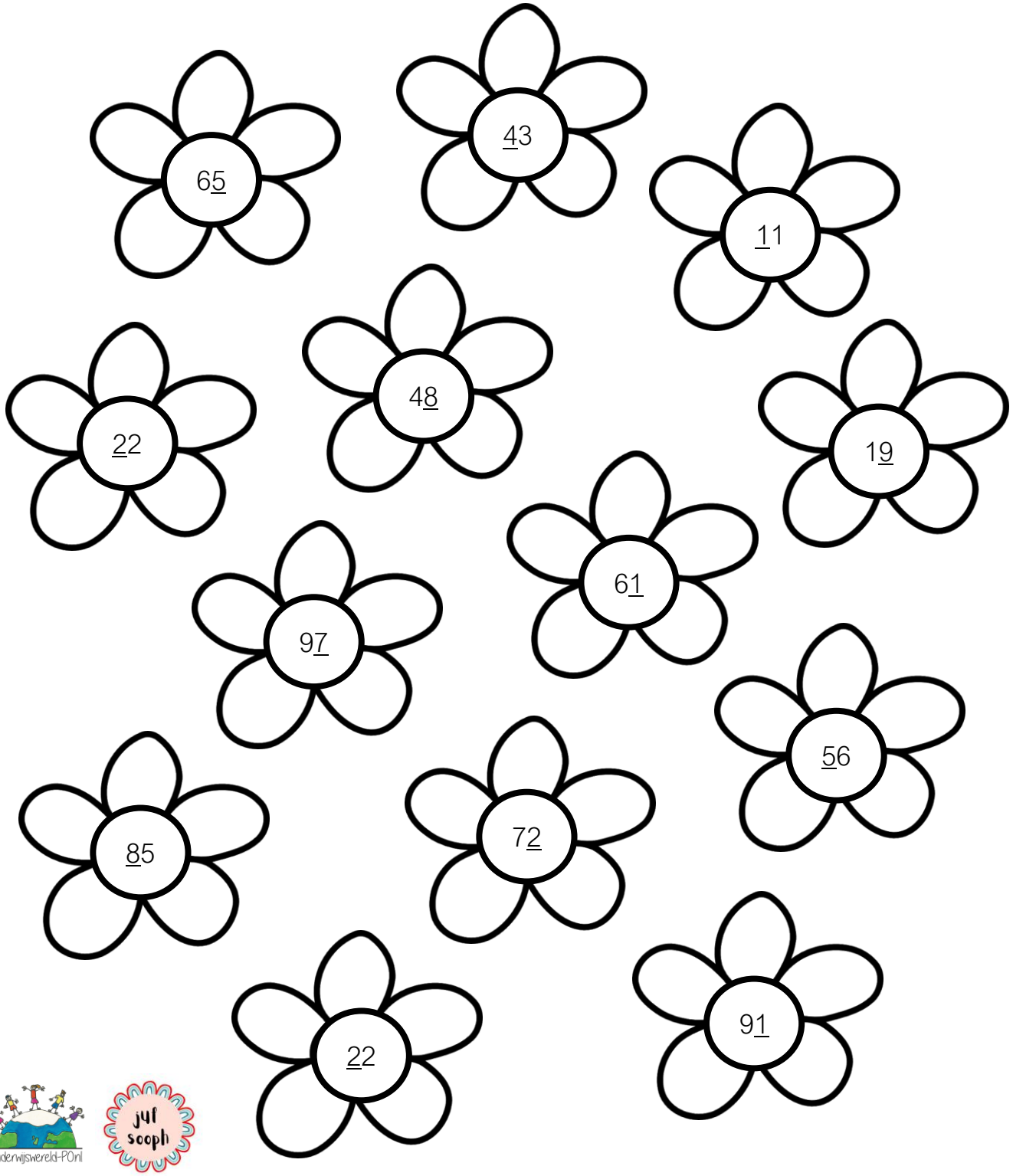

Kleur de bloemetjes in de juiste kleur. Kijk goed onder welk cijfer een streepje staat. Hoort dit cijfer bij de tienen of enen?

tienen enen

Onderwijswereld-PO.nl

juf sooph

Nakijkblad 1

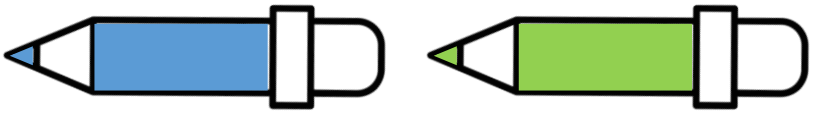

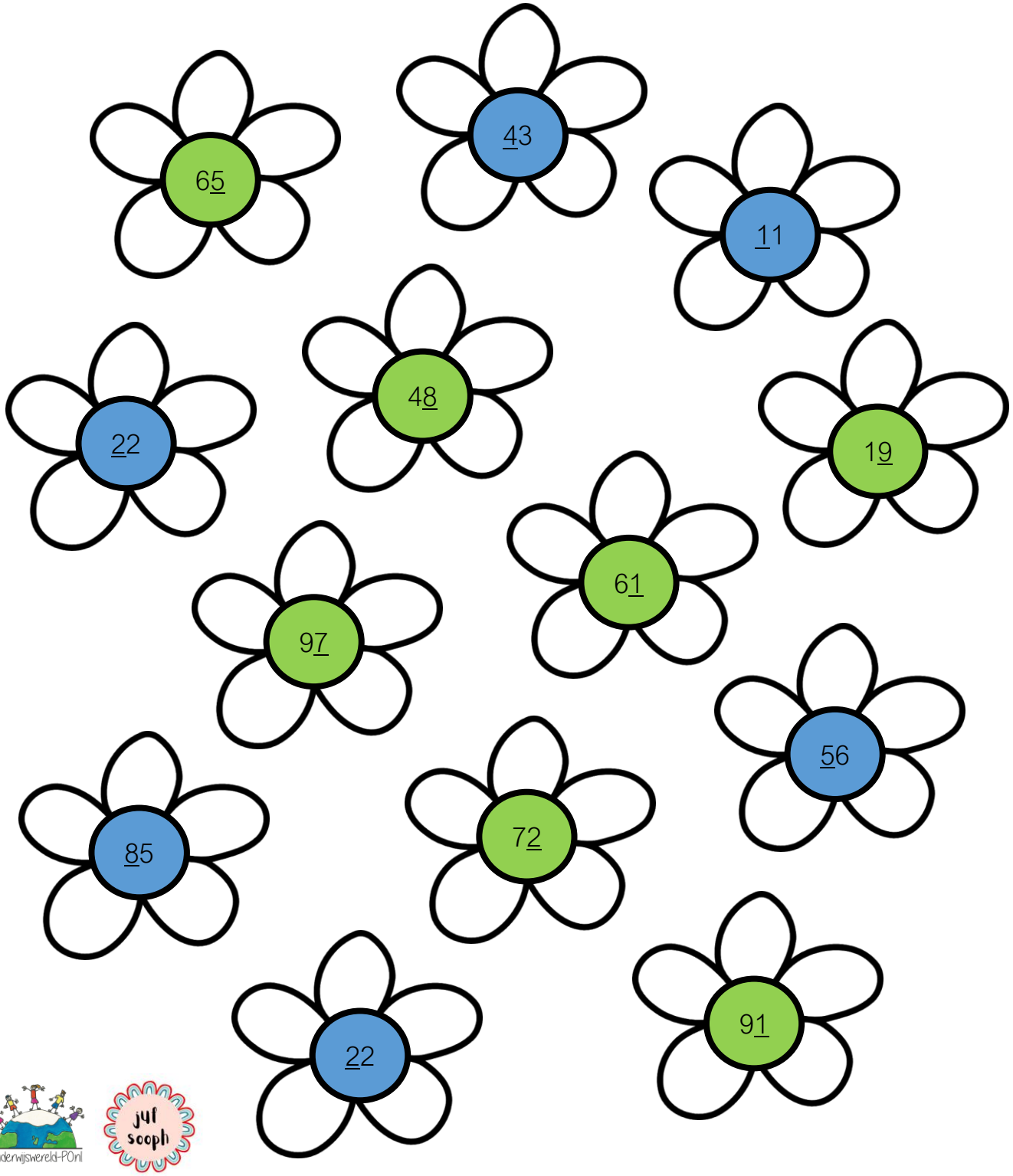

tienen enen

Onderwijswereld-PO.nl

juf sooph

Bloemenveld 2

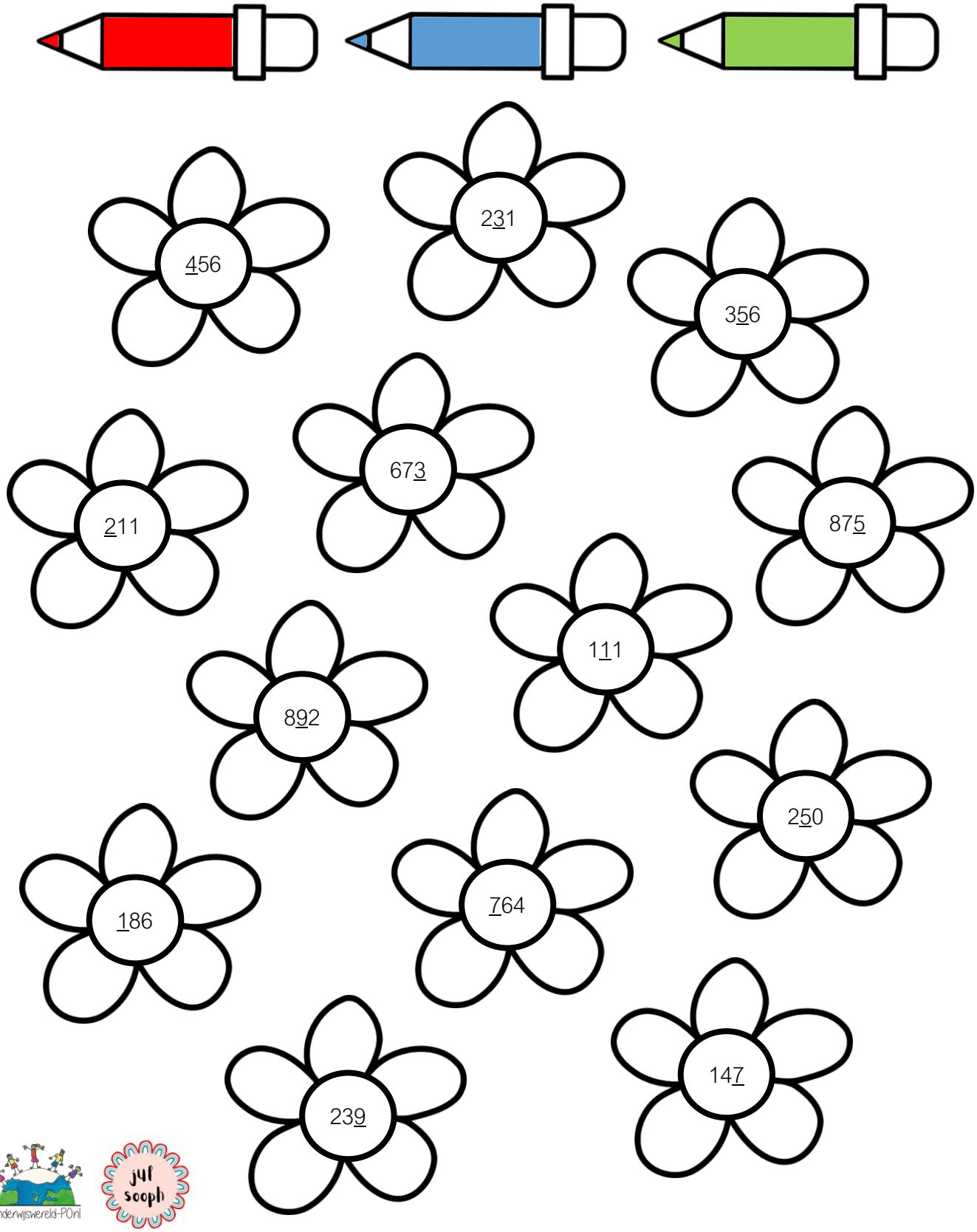

Kleur de bloemetjes in de juiste kleur. Kijk goed onder welk cijfer een streepje staat. Hoort dit cijfer bij de honderden, tienen of enen?

honderden | tienen | enen

Onderwijswereld-PO.nl

juf sooph

Nakijkblad 2

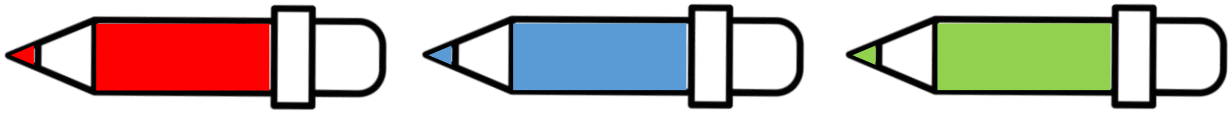

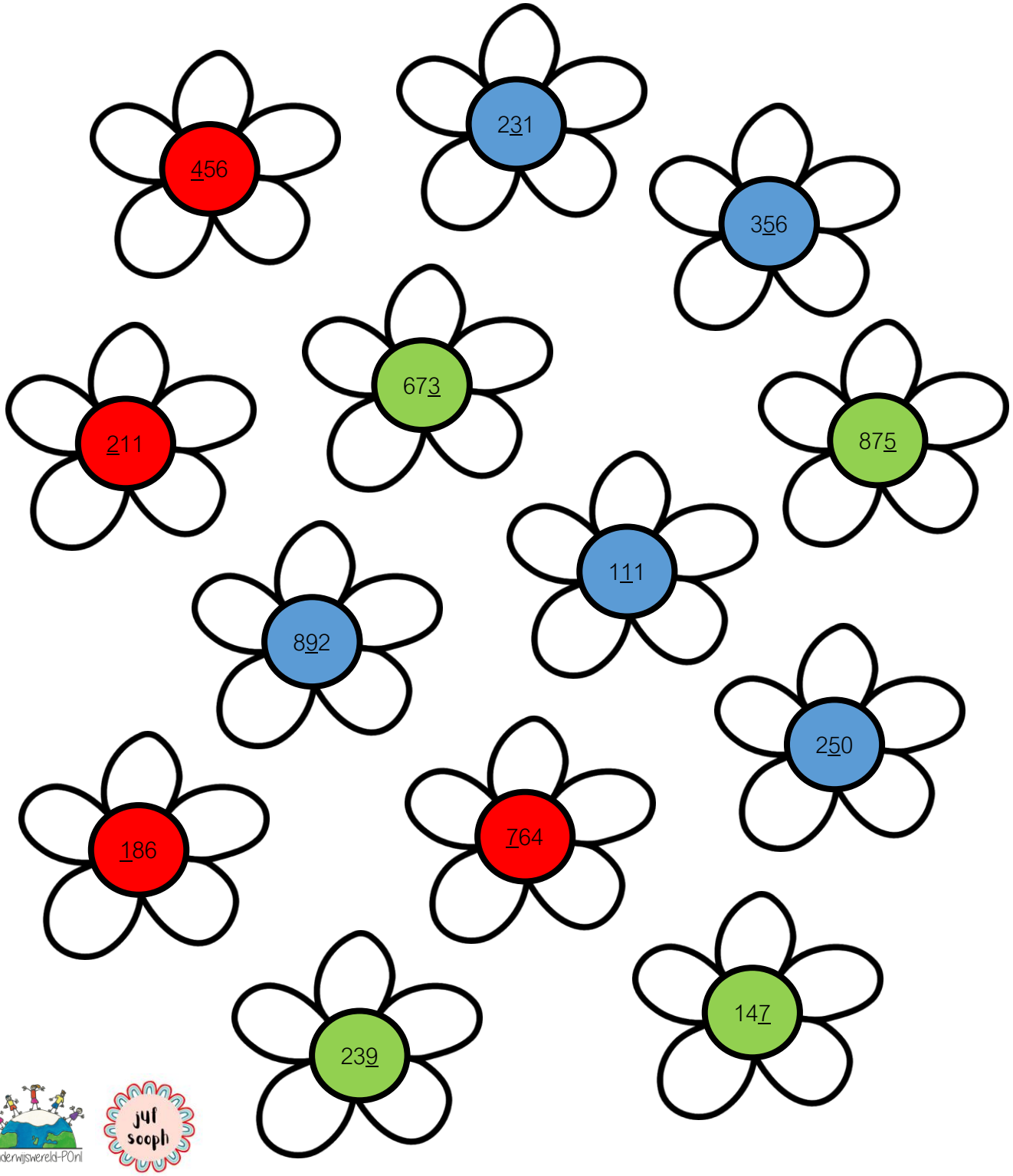

honderden tienen enen

Bloemenveld 3

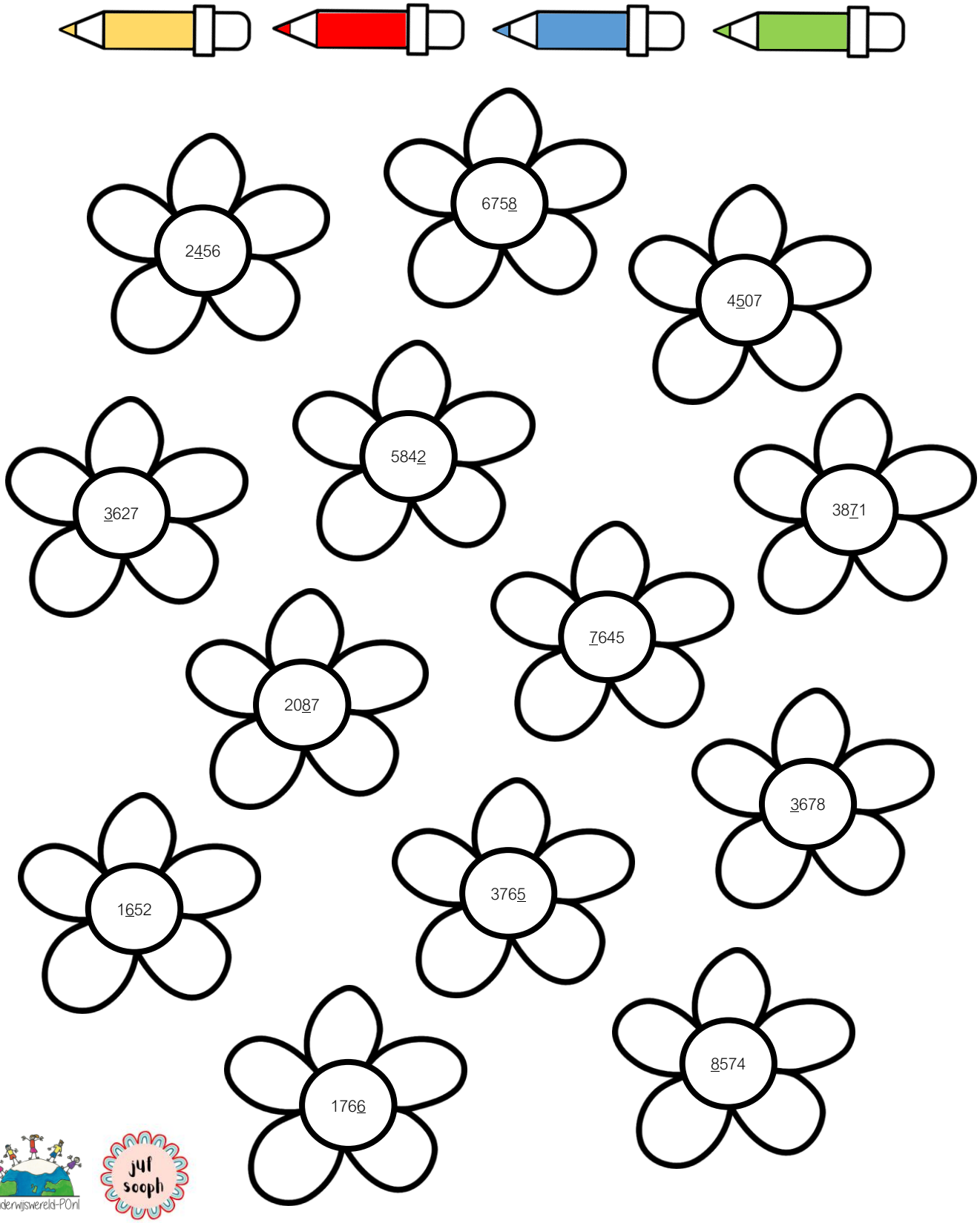

Kleur de bloemetjes in de juiste kleur. Kijk goed onder welk cijfer een streepje staat. Hoort dit cijfer bij de duizenden, honderden, tienen of enen?

duizenden honderden tienen enen

Onderwijswereld-PO.nl

juf sooph

Nakijkblad 3

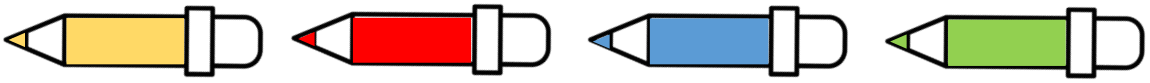

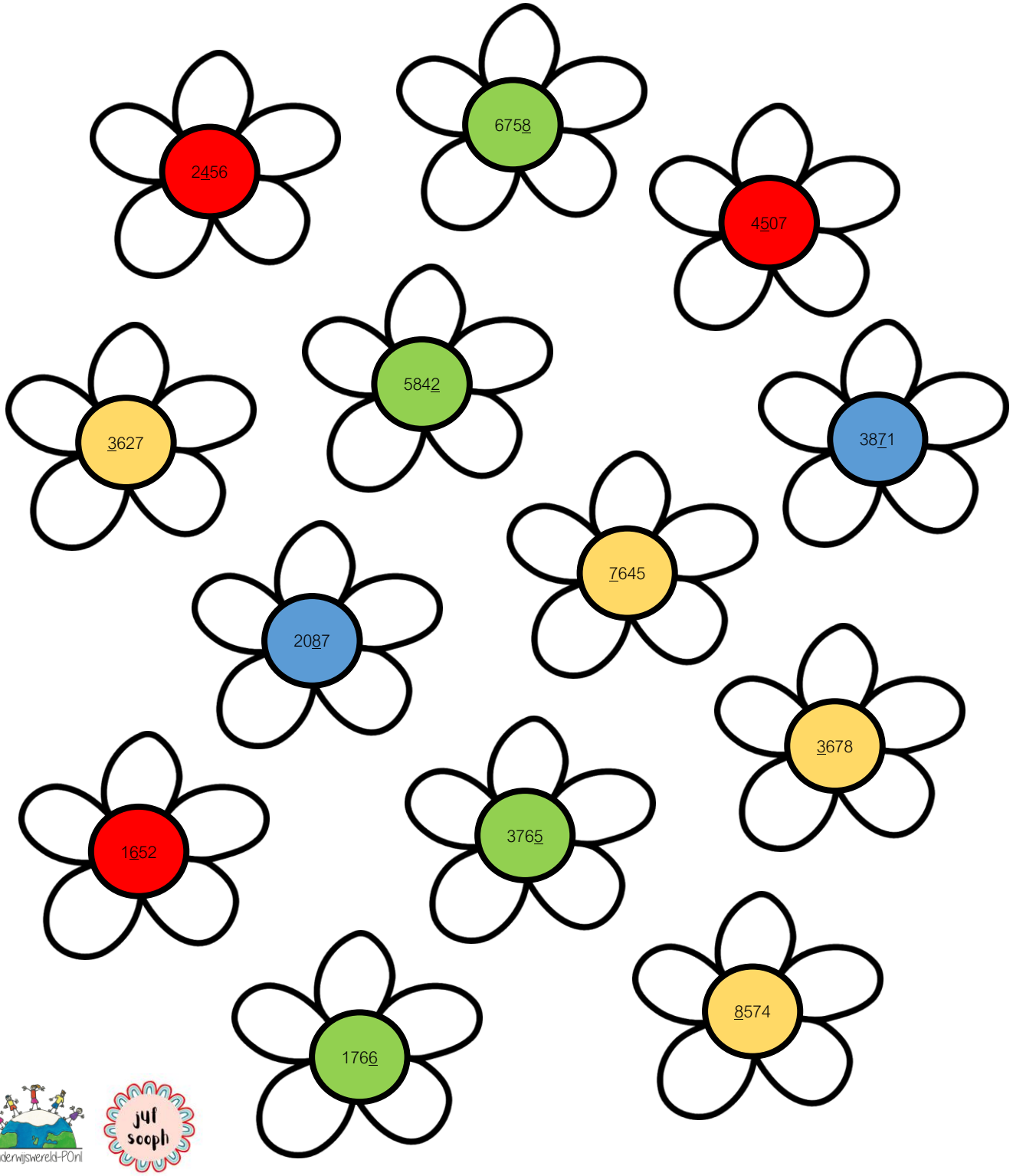

duizenden honderden tienen enen

Onderwijswereld-PO.nl

juf sooph